NAME _____ DATE _____

CAMPARING THE NUMBERS

Count the objects and fill in the number bond and place value chart. Complete the sentences to add the tens and ones.

1) 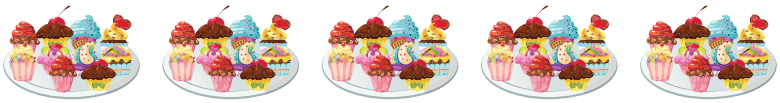

5 x 10 = 50

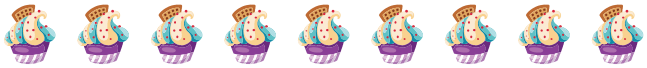

9 x 1 = 9

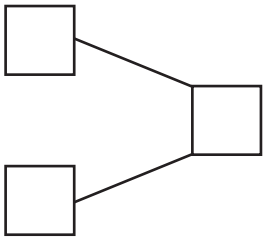

50 + 9 = ____.

How much 59 is more than 50 ? Ans: ____.

---

2) 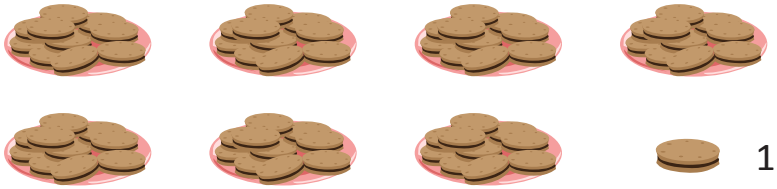

7 x 10 = 70

1 x 1 = 1

Tens	Ones

70 + 1 = ____.

How much 71 is more than 70 ? Ans: ____.

---

3) 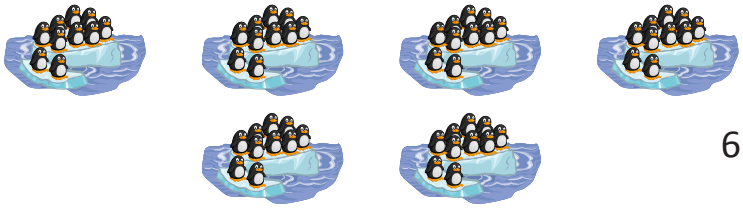

6 x 10 = 60

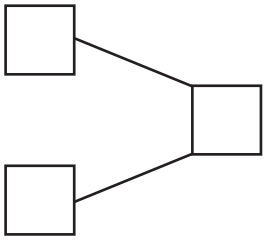

60 + 0 = ____.

How much 60 is more than 60 ? Ans: ____.

---

4) 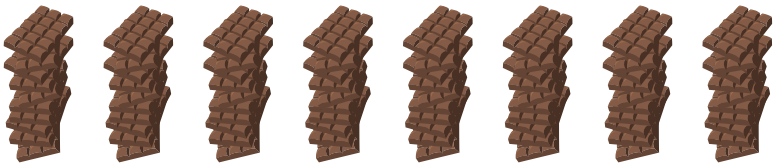

8 x 10 = 80

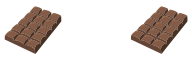

2 x 1 = 2

Tens	Ones

80 + 2 = ____.

How much 82 is more than 80 ? Ans: ____.

edubuzzkids.com © 2013. All Rights Reserved.